Practice with Area

Name of Polygon				
Picture	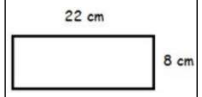	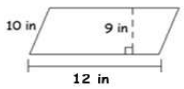	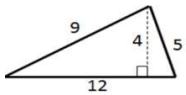	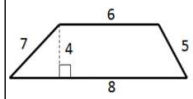
Write the formula				
Substitute for the variables (Show work)				
Solve. Include square units in your answer.				

Skills Practice

Find the area of each polygon. Show all steps!

Step 1: Write your formula.
Step 2: Substitute for the base(s) and height.
Step 3: Solve. Include units in your answer!

1. 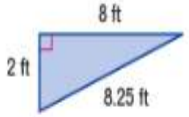

2. 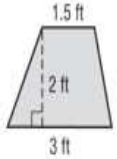

3. 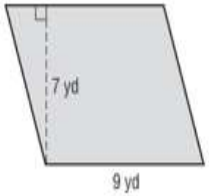

4. 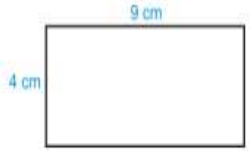

5. 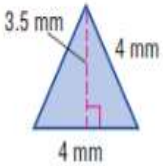

6. 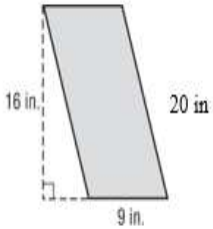

7. 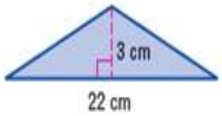

8. 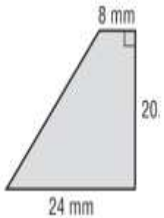