Find the area of each composite figure:

1)

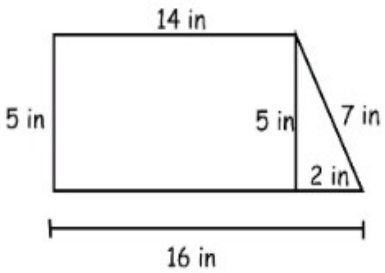

2)

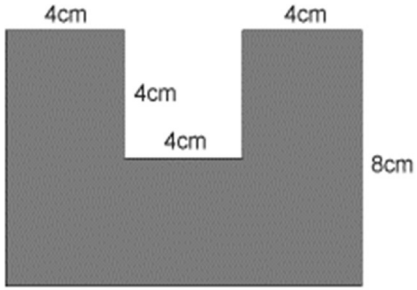

3)

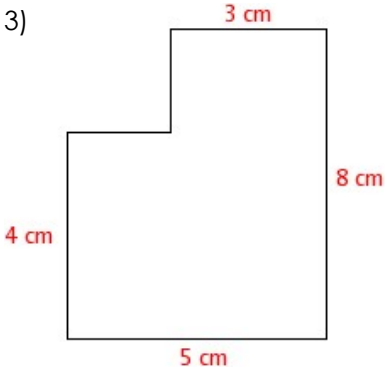

4)

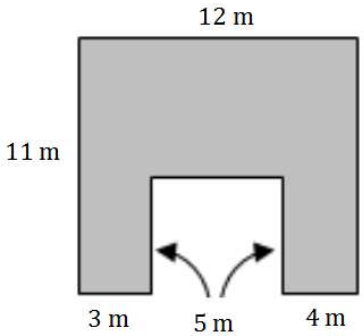

More Area Practice with Composite Figures

1)

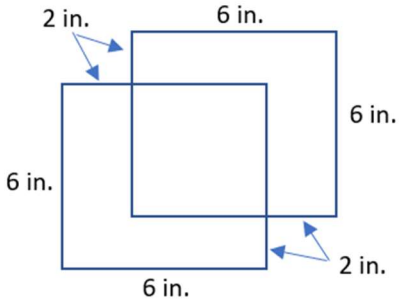

2)

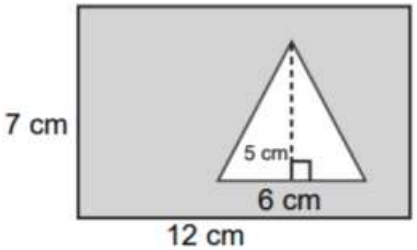

Find the area of the shaded region.

3)

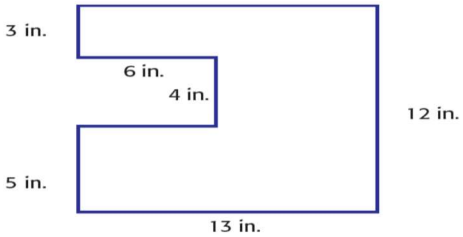

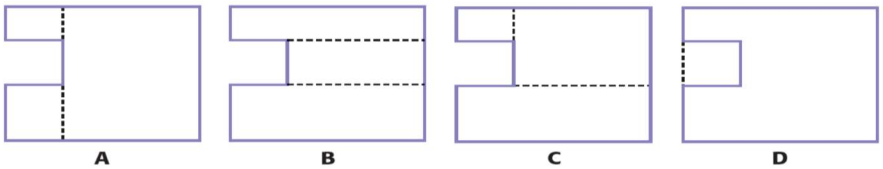

Match each math sentence with the correct division of the complex figure below.

4. $(6 \times 3) + (7 \times 7) + (13 \times 5)$

_____

5. $(6 \times 3) + (6 \times 5) + (7 \times 12)$

_____

6. $(13 \times 12) - (6 \times 4)$

7. $(13 \times 3) + (7 \times 4) + (13 \times 5)$