Area of Compound Shapes

Name: Key Class: _____

Find the area of the following compound shapes (not drawn to scale).

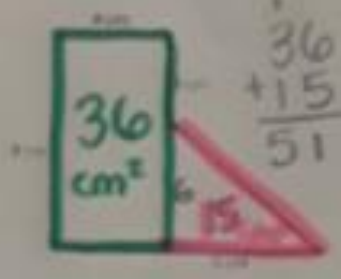

The dashed lines are perpendicular.

$36 + 15 = 51$

Area: 51 cm²

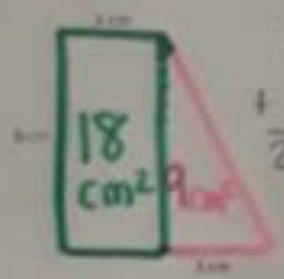

$18 + 9 = 27$

Area: 27 cm²

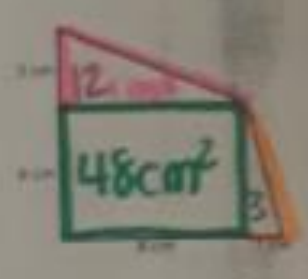

$12 + 48 + 3 = 63$

Area: 63 cm²

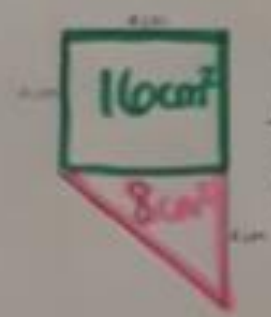

$16 + 8 = 24$

Area: 24 cm²

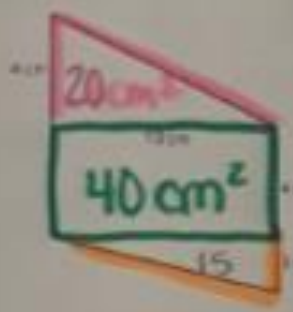

$20 + 40 + 15 = 75$

Area: 75 cm²

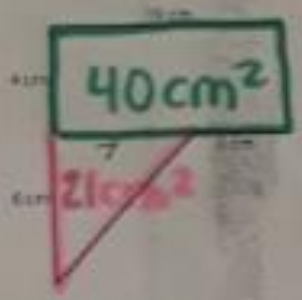

$40 + 21 = 61$

Area: 61 cm²

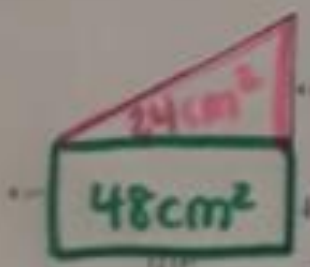

$24 + 48 = 72$

Area: 72 cm²

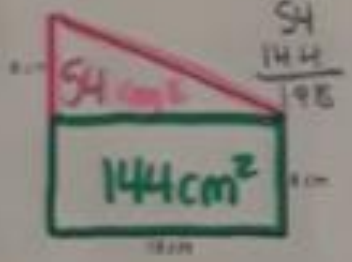

$54 + 144 = 198$

Area: 198 cm²

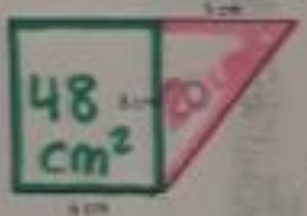

$48 + 20 = 68$

Area: 68 cm²