Name _____ Date _____

Area of Composite Shapes Practice Worksheet 1

1.

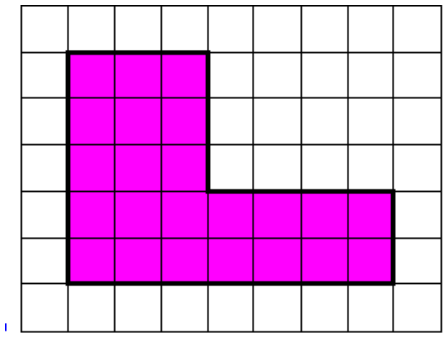

Find the area of the shaded region of the figure below. Each small square is 1 cm x 1cm.

2.

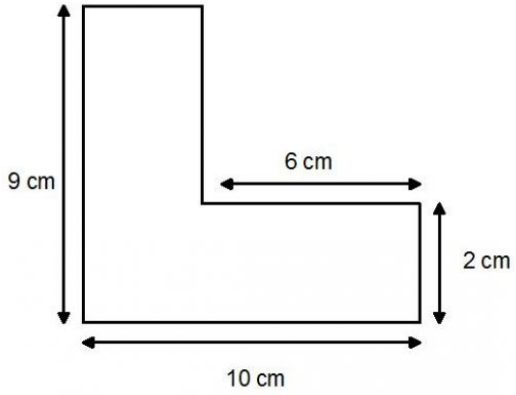

A piece of cardboard is cut in an L-shape as shown below. Find the total area of the cardboard.

3.

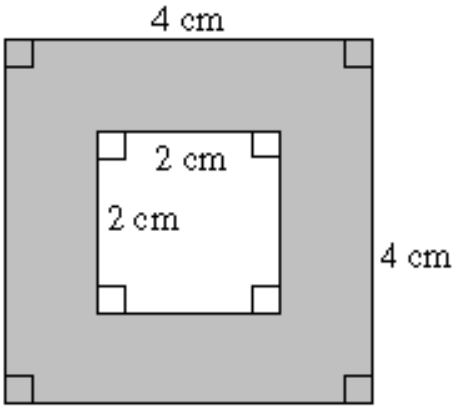

Find the area of the shaded region of the figure below.

Tons of Free Math Worksheets at: © www.MathWorksheetsLand.com

Name _____ Date _____

4.

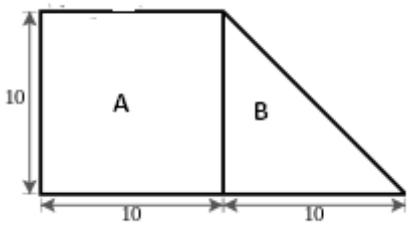

Find the area of the compound figure below.

5.

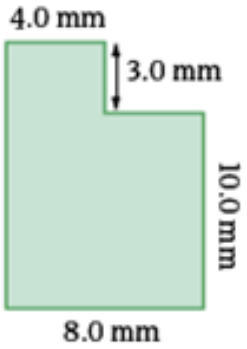

Find the total area of the composite shape below.

Tons of Free Math Worksheets at: © www.MathWorksheetsLand.com